Maths Task

Time

Can you predict (guess) how long it will take you to do the following activities ...

Activity	Estimate (guess) time	Actual time
20 star jumps 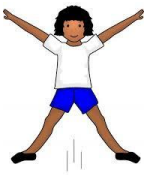		
Run up and down the stairs 3 times 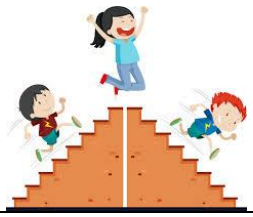		
Write or type your name 5 times 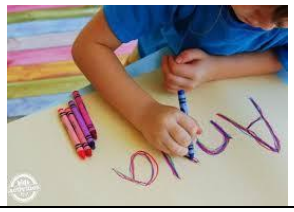		
Read a page of a book 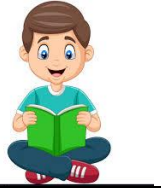		
Count to 10 five times. 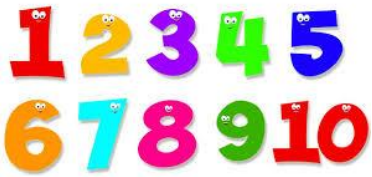		
Choose your own!		