Money Totals 1

Name _____

Count the coins then draw the coins needed to make the amounts.

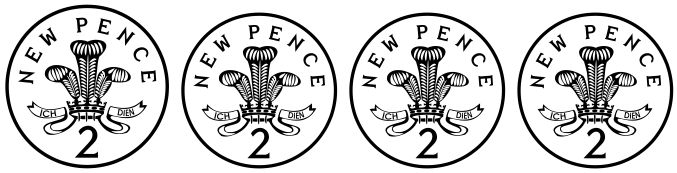

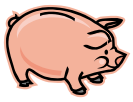

15p

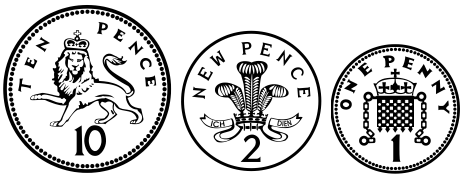

19p

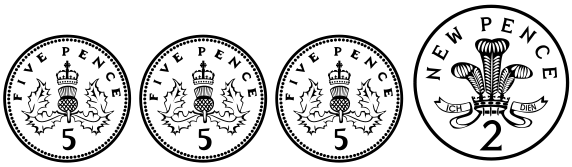

25p

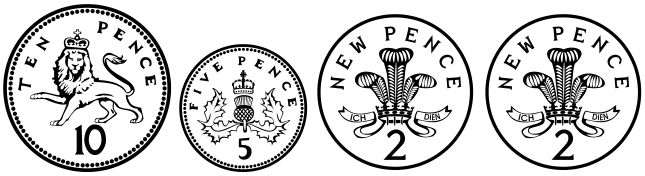

27p

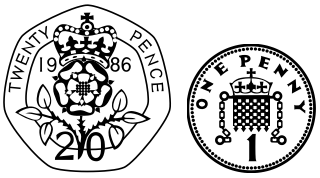

30p

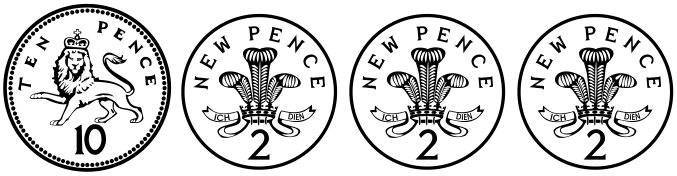

32p

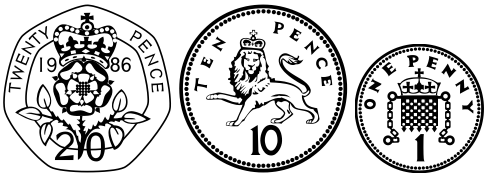

38p